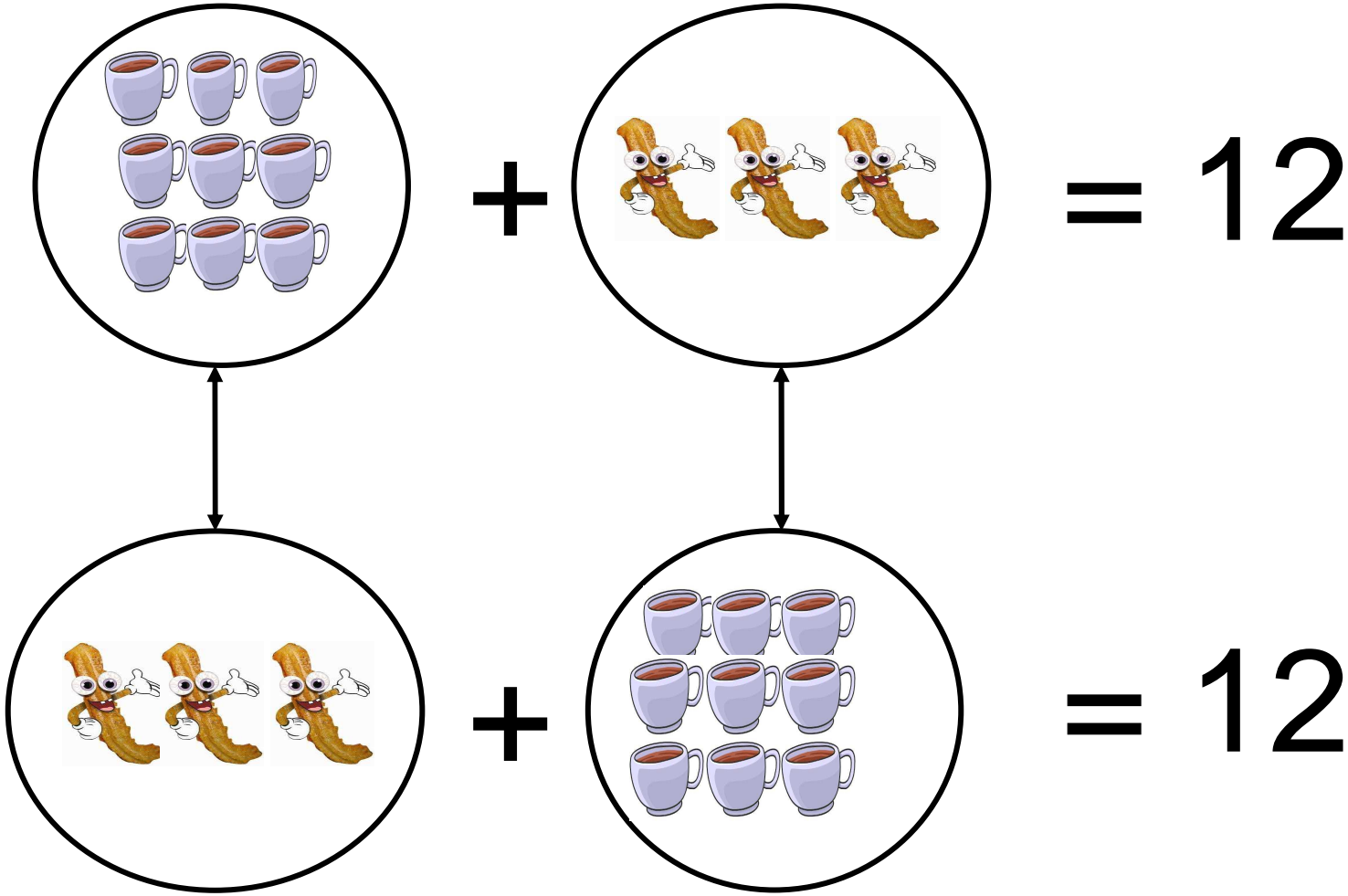

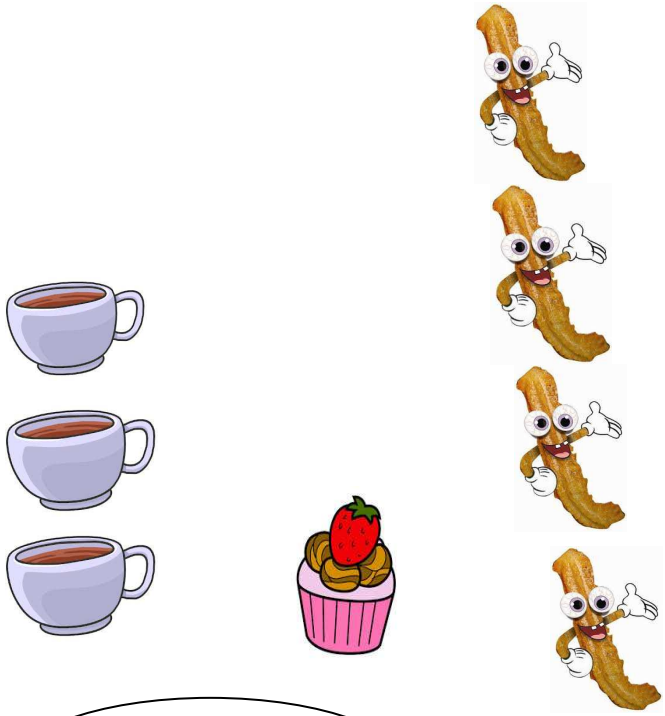

BATUGAIA + BATUGAIA = BATURA

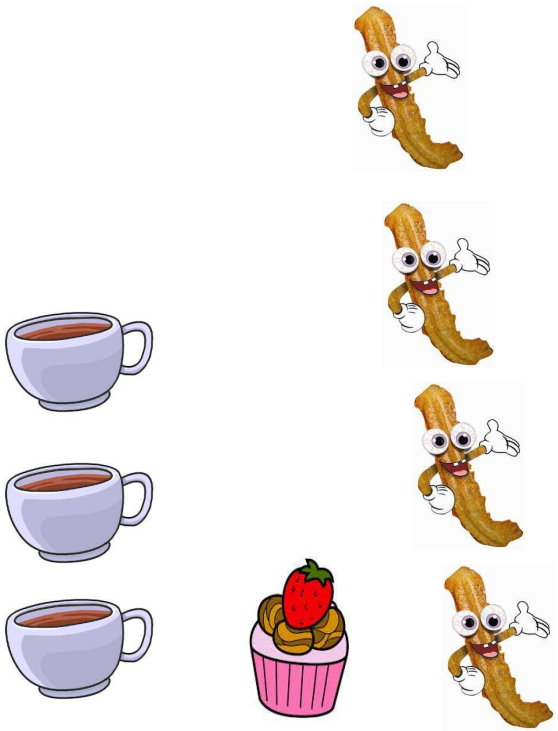

$$3 + 1 + 4 = 8$$

$$4 + 4 = 8$$

$$3 + 1 + 4 = 8$$

$$3 + 5 = 8$$

$$\begin{array}{r} 30140 \\ +\ 4966 \\ \hline 35106 \end{array} \quad = \quad \begin{array}{r} 4966 \\ 30140 \\ \hline 35106 \end{array}$$

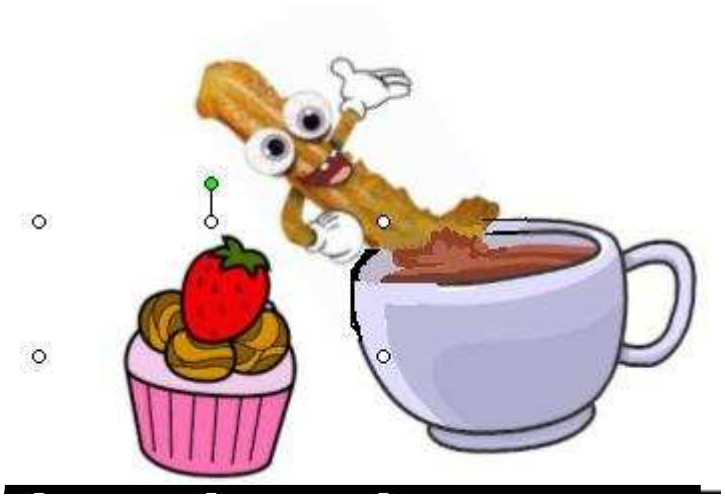

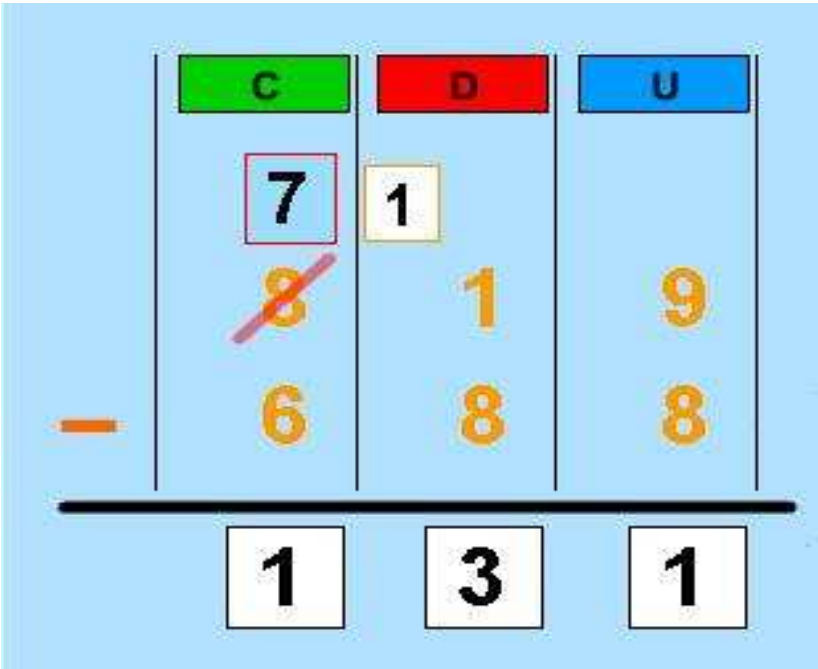

berdinak

KENKIZUNA

KENTZAILEA

KENDURA

ZELAN JAKIN KENKETA ONDO ALA TXARTO DAGOEN?

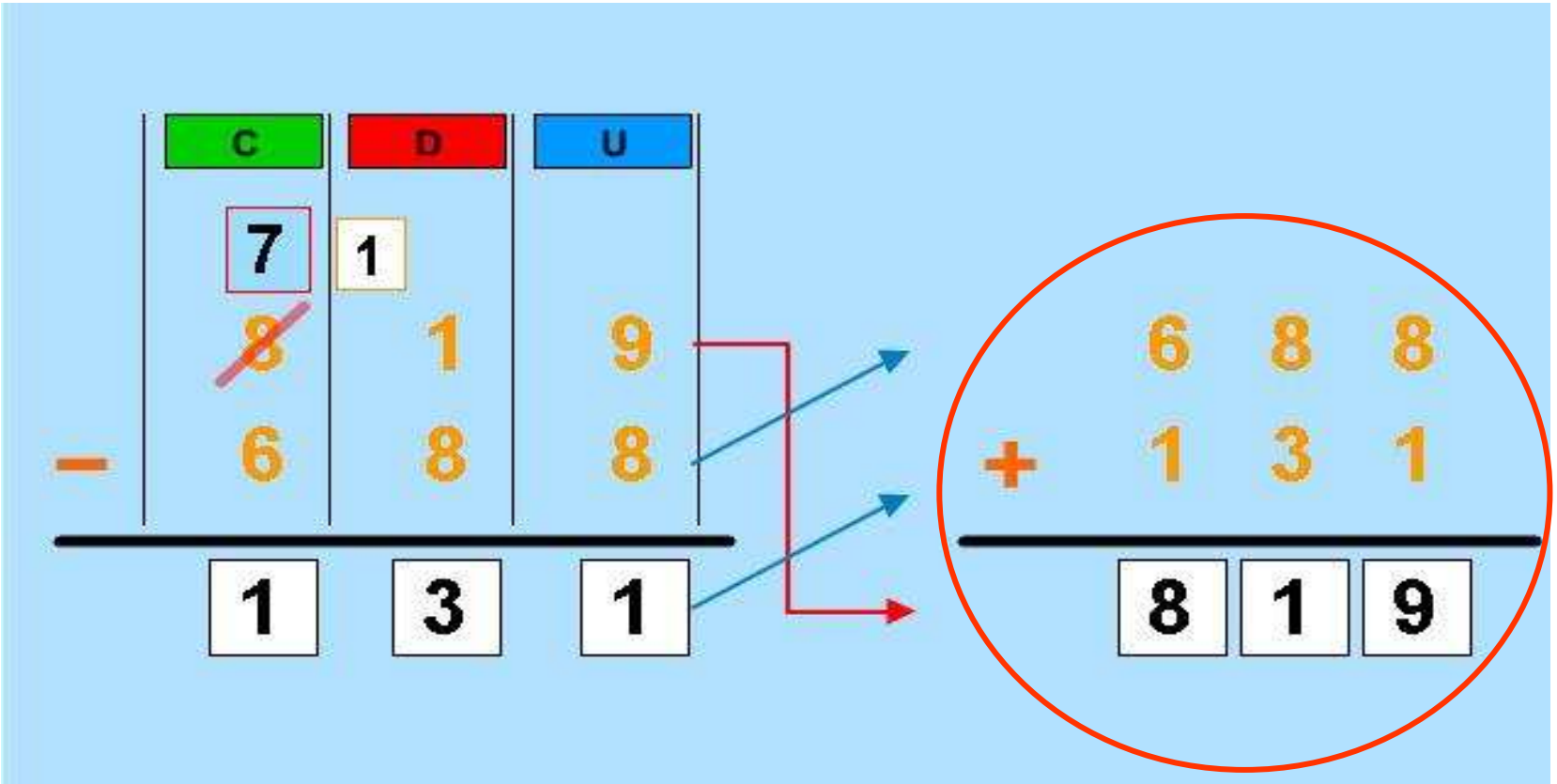

KENTZAILEA + KENDURA = KENKIZUNA